♡ Hello

Tech Monday

An Initiative of **TECHKNOWSKOLA**

JOIN US

CLICK HERE TO REGISTER.

www.techknowskola.com

By engineer's & innovator's
TECHKNOWSKOLA
The Technology School

ELECTRONIC CIRCUIT

Write the words under the pictures.

switch / battery / wire / bulb

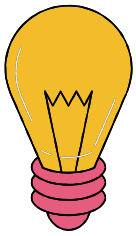

.....

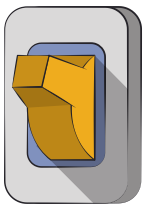

.....

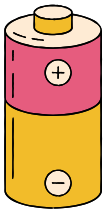

.....

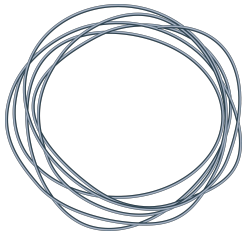

.....

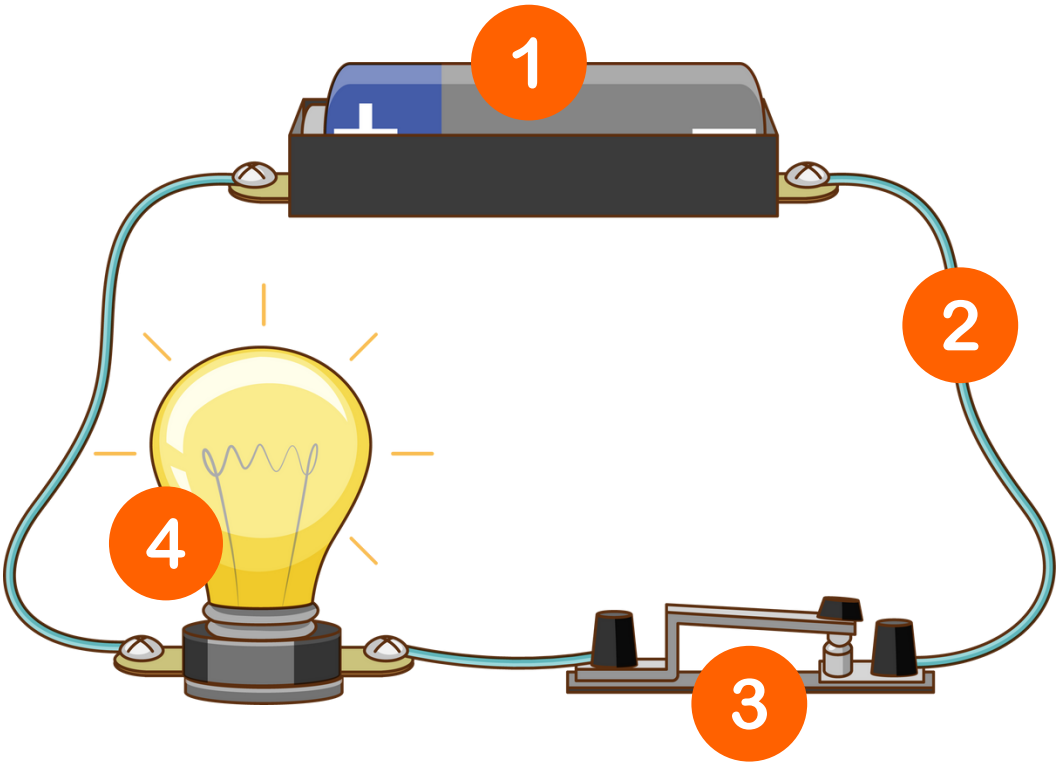

Write the components of the electronic circuit below.

TRY TO BUILD THIS CIRCUIT INTO YOUR ATAL TINKERING LAB!

1- .....

2- .....

3- .....

4- .....

Copyright © 2022, TechKnowSkola.com

By engineer's & innovator's
TECHKNOWSKOLA
The Technology School

ELECTRONIC CIRCUIT

Complete the table with the functions of the components.

COMPONENT	ITS NAME	EXAMPLE	ITS FUNCTION
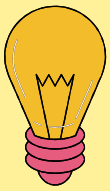	Electrical load	Light bulb	....
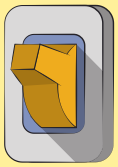	Controller	Switch	....
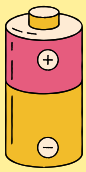	Energy source	Battery	....
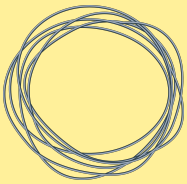	Conductor	Wire	....

What effects can an electric current produce?

.....

.....

.....

Why does the element in a light bulb glow
while the element in a kettle become hot?

.....

.....

.....

Copyright © 2022, TechKnowSkola.com